higher education & training

Department:
Higher Education and Training
REPUBLIC OF SOUTH AFRICA

T700**(E)**(A1)T

NATIONAL CERTIFICATE

FITTING AND MACHINING THEORY N2

(11022032)

1 August 2019 (X-Paper)
09:00–12:00

Calculators may be used.

This question paper consists of 11 pages and 1 formula sheet.

DEPARTMENT OF HIGHER EDUCATION AND TRAINING
REPUBLIC OF SOUTH AFRICA

NATIONAL CERTIFICATE
FITTING AND MACHINING THEORY N2
TIME: 3 HOURS
MARKS: 100

NOTE: If you answer more than the required number of questions only the required number will be marked. ALL work you do NOT want to be marked must be clearly crossed out.

INSTRUCTIONS AND INFORMATION

1. Answer ALL the questions in SECTION A, except for QUESTION 1 where either QUESTION 1.1 or QUESTION 1.2 must be answered.

2. Answer any TWO questions in SECTION B.

3. Read ALL the questions carefully.

4. Number the answers according to the numbering system used in this question paper.

5. Write neatly and legibly.

Copyright reserved

SECTION A

QUESTION 1: OCCUPATIONAL SAFETY (Answer only QUESTION 1.1 or QUESTION 1.2.)

1.1 Choose a term from COLUMN B that matches a description in COLUMN A. Write only the letter (A–F) next to the question number (1.1.1–1.1.5) in the ANSWER BOOK.

COLUMN A		COLUMN B	
1.1.1	Fixed in position and adjusted to within 3 mm of the surface of the grinding wheel	A	metal flange
1.1.2	Machine guard used for shafts, pulleys and gears	B	ventilated area
1.1.3	Outside diameter not less than one third of grinding wheel diameter	C	point-of-operation guard
1.1.4	Where to store compressed gas cylinders	D	work rest
1.1.5	Machine guard covering circular saw blades, guillotine knives and punch press dies	E	transmission guard
		F	concrete store

(5 × 1)

OR

1.2 Choose a word from COLUMN B that matches a description in COLUMN A. Write only the letter (A–F) next to the question number (1.2.1–1.2.5) in the ANSWER BOOK.

COLUMN A		COLUMN B	
1.2.1	Term used to describe a mine that has flammable gases	A	first aid certificates
1.2.2	Person of authority who appoints drivers of self-propelled mobile machines	B	calcium carbide
1.2.3	Never to be stored or left in the underground workings of a mine	C	regional director
1.2.4	Must be renewed every 3 years	D	manager
1.2.5	Person of authority who consents to disturbing place of accident	E	boilers
		F	fiery

(5 × 1) **[5]**

QUESTION 2: COUPLINGS

2.1 Name the group of the coupling that would be used in the following cases:

2.1.1 Where accurate alignment of the connecting shafts is guaranteed.

2.1.2 Where there is a small degree of misalignment of the connecting shafts.

(2 × 1) (2)

2.

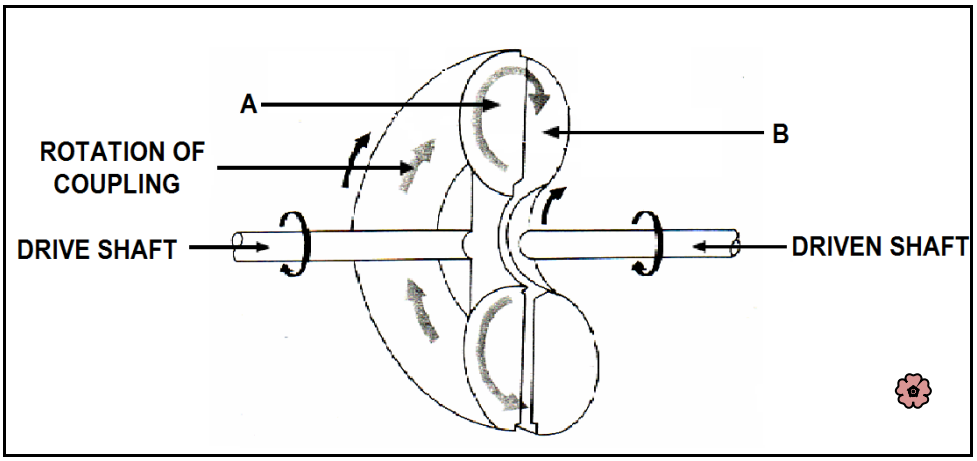

FIGURE 1

2 FIGURE 1 shows a diagram of a coupling.

2.2.1 Name the coupling shown in FIGURE 1. (1)

2.2.2 Name the group to which this coupling belongs. (1)

2.2.3 Name parts A and B by writing the answer next to the letter (A–B) in the ANSWER BOOK. (2)

[6]

QUESTION 3:

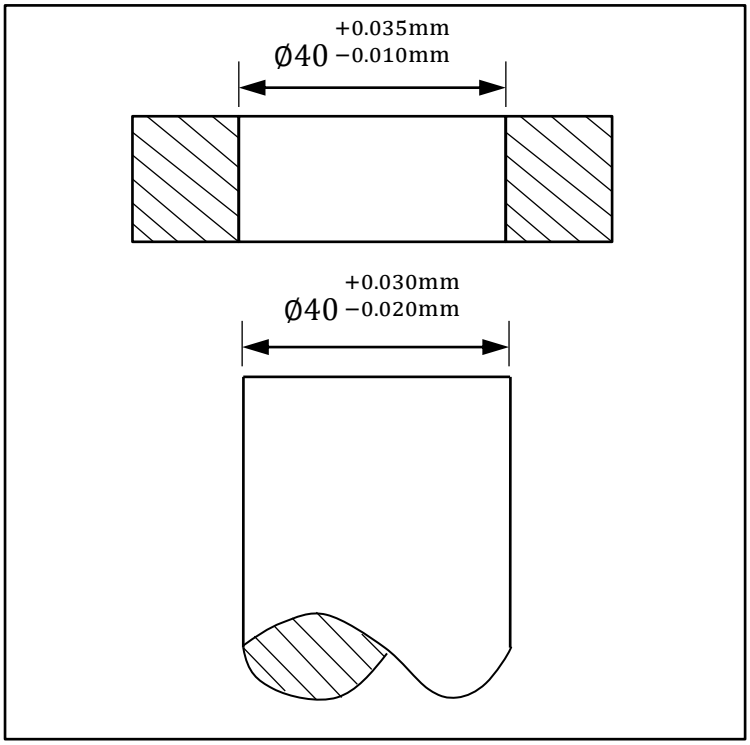

FIGURE 2

LIMITS AND FITS

A shaft and bush have to be machined according to the dimensions in FIGURE 2 below.

Determine each of the following:

3.1 High limit of shaft (1)

3.2 High limit of bush (1)

3.3 Low limit of shaft (1)

3.4 Maximum allowance of fitted parts (2)

3.5 Minimum allowance of fitted parts (2)
[7]

QUESTION 4: BEARINGS

4.1 State the function of a bearing. (1)

4.2 Name FOUR different types of materials that are used to manufacture *plain bearings.* (4)
[5]

QUESTION 5 : LUBRICATION AND VALVES

5.1 Name THREE lubricating devices associated with gravity feed lubrication. (3)

5.2 Explain the working principle of a *foot valve*. (3)
[6]

QUESTION 6: PACKING, STUFFING BOXES, JOINTS AND WATER PIPE SYSTEMS

6.1 List FOUR factors to consider when choosing jointing materials. (4)

6.2 Why do the gunmetal rings in a steam assembly have a wedge design? (1)

6.3 State FOUR advantages of using plastic piping. (4)
[9]

QUESTION 7: PUMPS

7.1 Name the type of reciprocating pump that are described below:

7.1.1 Has only one inlet and one delivery valve.

7.1.2 Liquid is drawn in and delivered during the same stroke.

7.1.3 The high-pressure seal reciprocates with the piston.

(3 × 1) (3)

7.2 Name THREE types of pumps that are classified as *rotary pumps*. (3)
[6]

Copyright reserved

QUESTION 8:

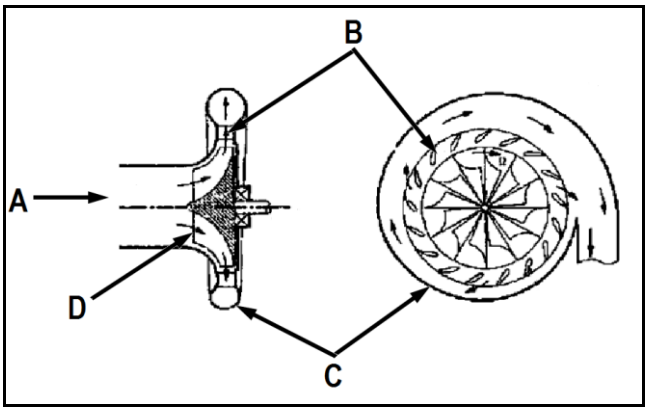

FIGURE 3 **[4]**

COMPRESSORS

Name the marked components of the single-stage centrifugal compressor shown in FIGURE 3 by writing the answer next to the letter (A–D) in the ANSWER BOOK.

QUESTION 9: V-BELTS, GEAR DRIVES, CHAIN DRIVES AND REDUCTION GEARBOXES

9.1 Name TWO methods that are used to couple two shafts that are parallel with each other. (2)

9.2 What should the deflection be if a belt of a V-belt drive is to have the correct tension? (1)

9.3 State THREE uses of gear drives. (3)

9.4 When maintaining chain drives, state the action that should be taken when inspecting the following:

9.4.1 The sprocket bearings. (1)

9.4.2 The sag of the chain. (1)

9.5 Give TWO reasons why it is not possible to drive the rollers of a rolling mill directly from a motor. (2)

9.6 Name the TWO types of reduction gearboxes used in industry. (2)

[12]

TOTAL SECTION A: 60

SECTION B

Answer any TWO of the following questions in SECTION B.

QUESTION 10: HYDRAULICS AND PNEUMATICS

10.1 State THREE main functions of oil in a hydraulic system. (3)

10.2 Make neat, freehand sketches of the ISO symbols representing each of the following hydraulic components:

10.2.1 Hydraulic pump

10.2.2 Pressure relief valve

10.2.3 Reservoir

(3 × 1) (3)

10.3 State the function of the following hydraulic components:

10.3.1 Hydraulic pump (1)

10.3.2 Pressure relief valve (1)

10.3.3 Reservoir (1)

10.4 Name the component that is used to generate signals for the purpose of sensing, processing and controlling in a hydraulic circuit. (1)

10.5 Identify each of the following ISO pneumatic symbols:

10.5.1 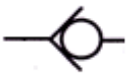

10.5.2 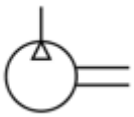

10.5.3 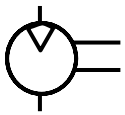

10.5.4 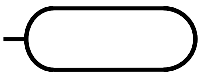

10.5.5 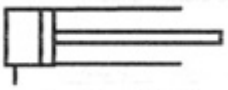

(5 × 1) (5)

10.6 Indicate whether the following statements are TRUE or FALSE. Choose the answer and write only 'True' or 'false' next to the question number (10.6.1–10.6.4) in the ANSWER BOOK.

10.6.1 Hydraulic systems are cheaper to set up than pneumatic systems.

10.6.2 It is important to document all checks and inspections of compressors in a log book.

10.6.3 Power losses occurring over long distances are a disadvantage in pneumatic systems.

(3 × 1) (3)

10.7 Give TWO reasons for using pneumatic systems in the manufacturing of chemicals and explosives. (2)

[20]

AND/OR

QUESTION 11: CENTRE LATHES

11.1 State TWO uses of lathe steadies. (2)

11.2 Name the steady that you would use in each of the following applications:

11.2.1 To turn a long, small diameter shaft

11.2.2 To support a square bar that must be bored

(2 × 1) (2)

11.3 Define the term *helix angle*. (1)

11.4 A three-start square thread with a 10 mm pitch is to be cut on a centre lathe with a 5 mm pitch lead screw.

Calculate the following if the pitch diameter (mean diameter) of the thread is 155 mm:

NOTE: Assume the clearance angle to be 3°.

11.4.1 Helix angle of the thread (3)

11.4.2 Leading angle of the screw cutting tool used (2)

11.4.3 Following angle of the screw cutting tool used (2)

11.5 A steel pin with a diameter of 20 mm is machined on the lathe at a spindle speed of 24 r/sec.

Calculate the cutting speed of the specific metal in metres per minute. (3)

11.6 The time taken to complete a longitudinal cut along a workpiece 700 mm long and rotating at a speed of 130 r/min is 15 minutes.

Calculate the feed of the cutting tool in mm per revolution. (3)

11.7 Name the command types for each of the following CNC functions:

11.7.1 Code commands for the machine to prepare for a specific machine cycle

11.7.2 On-off function of the CNC lathe motor

(2 × 1) (2)

[20]

AND/OR

QUESTION 12: MILLING MACHINES AND SURFACE GRINDERS

12.1 State the function of the *sector-arms* on the index plate of the dividing head. (1)

12.2 Distinguish between the Cincinnati index plate and the Brown and Sharp index plate. (2)

12.3 Name the milling cutter used to produce wide flat surfaces. (1)

12.4 Calculate the required indexing for an angular groove of 42°45' using a Brown and Sharp dividing head.

THE BROWN AND SHARP DIVIDING HEAD						
NUMBER OF HOLES						
Plate 1	15	16	17	18	19	20
Plate 2	21	23	27	29	31	33
Plate 3	37	39	41	43	47	49

(7)

12.5 List FOUR reasons for using nicked helical milling cutters. (4)

12.6 Explain the following terms which apply to grinding wheels:

12.6.1 Grit size

12.6.2 Grade of the grinding wheel

12.6.3 Structure of the grinding wheel

12.6.4 Structure number

(4 × 1) (4)

12.7 State the reason for surface grinding. (1)

[20]

TOTAL SECTION B: 40
GRAND TOTAL: 100

Copyright reserved

FITTING AND MACHING THEORY N2

FORMULA SHEET

$f = ft \times T \times N$

$$S = \frac{\pi DN}{60}$$

$$S = \pi DN$$

$$\frac{40}{N}$$

$$\frac{N}{9°}$$

$$Set - over = \frac{D - d}{2} \times \frac{length\ of\ workpiece}{length\ of\ taper}$$

$$tan\ \frac{\theta}{2} = \frac{X}{L}$$

$$Leading\ angle = 90° - (Helix\ angle + clearance\ angle)$$

$$Following\ angle = 90° + (Helix\ angle - clearance\ angle)$$

$$Lead = No\ of\ starts \times pitch$$

Copyright reserved